Name:_____ **Period**: A1 A2 A3 A4 B1 B2 B3 B4

FAULT LINE MAP

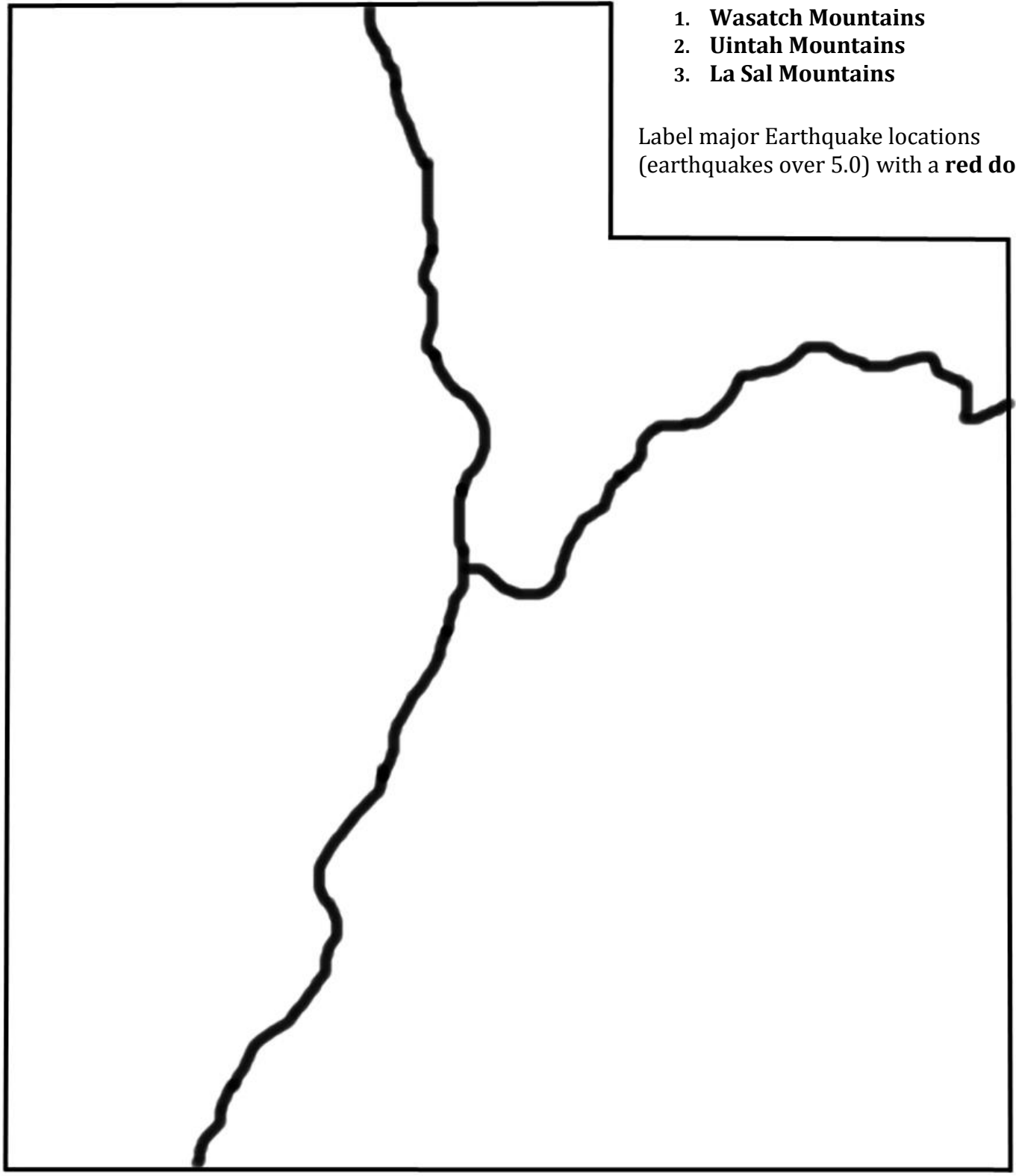

Directions: Use the Atlas maps and the maps on page 17 and 25 of your textbook to fill in the Map below.

Label the Mountains and color them **brown**:

1. **Wasatch Mountains**
2. **Uintah Mountains**
3. **La Sal Mountains**

Label major Earthquake locations (earthquakes over 5.0) with a **red dot**

WATER MAP

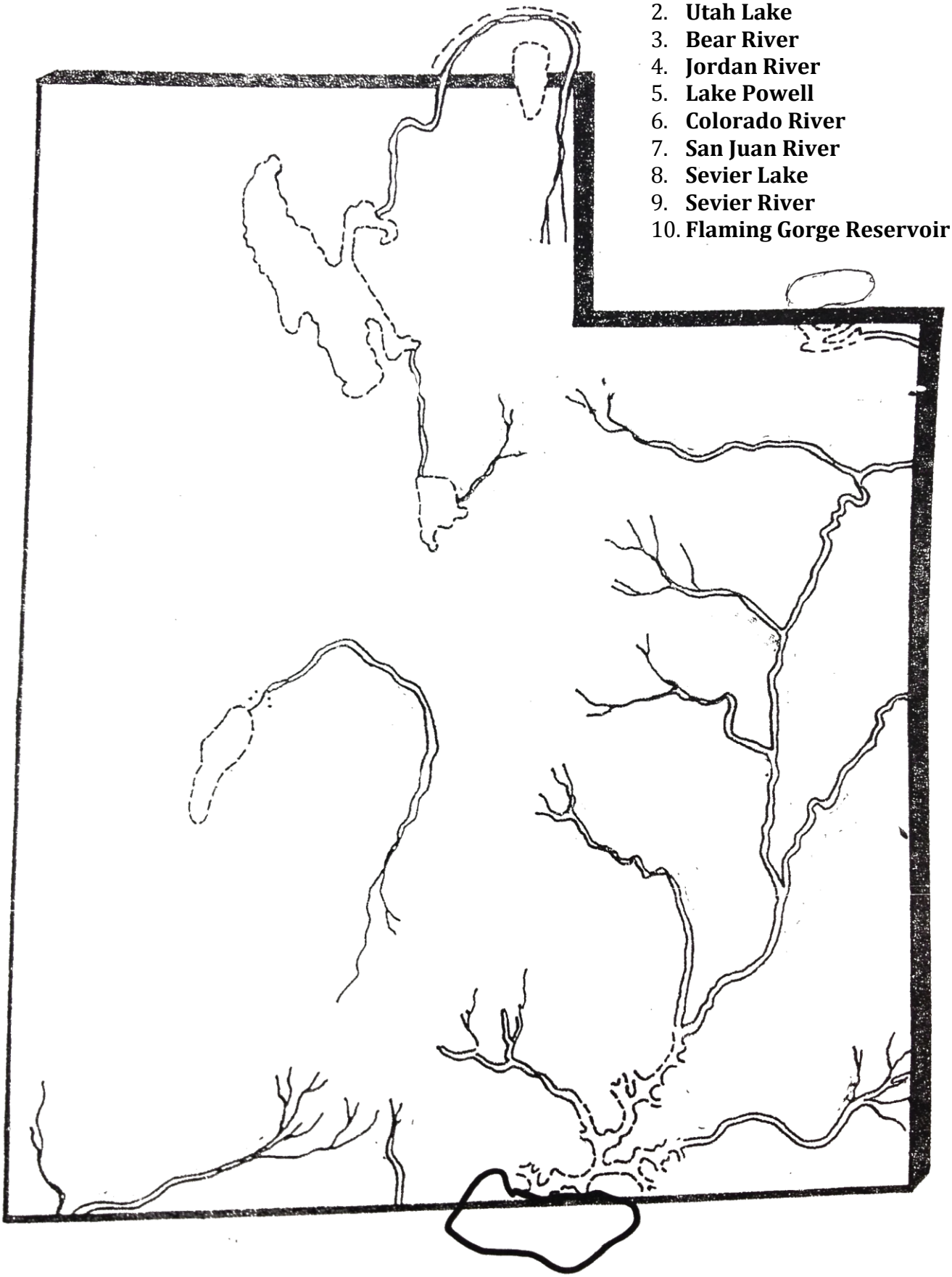

Directions: Use the Maps on page 25 of the Utah History Textbook to find the following bodies of water, and them color them **blue**:

1. **Great Salt Lake**
2. **Utah Lake**
3. **Bear River**
4. **Jordan River**
5. **Lake Powell**
6. **Colorado River**
7. **San Juan River**
8. **Sevier Lake**
9. **Sevier River**
10. **Flaming Gorge Reservoir**

WILDLIFE MAP

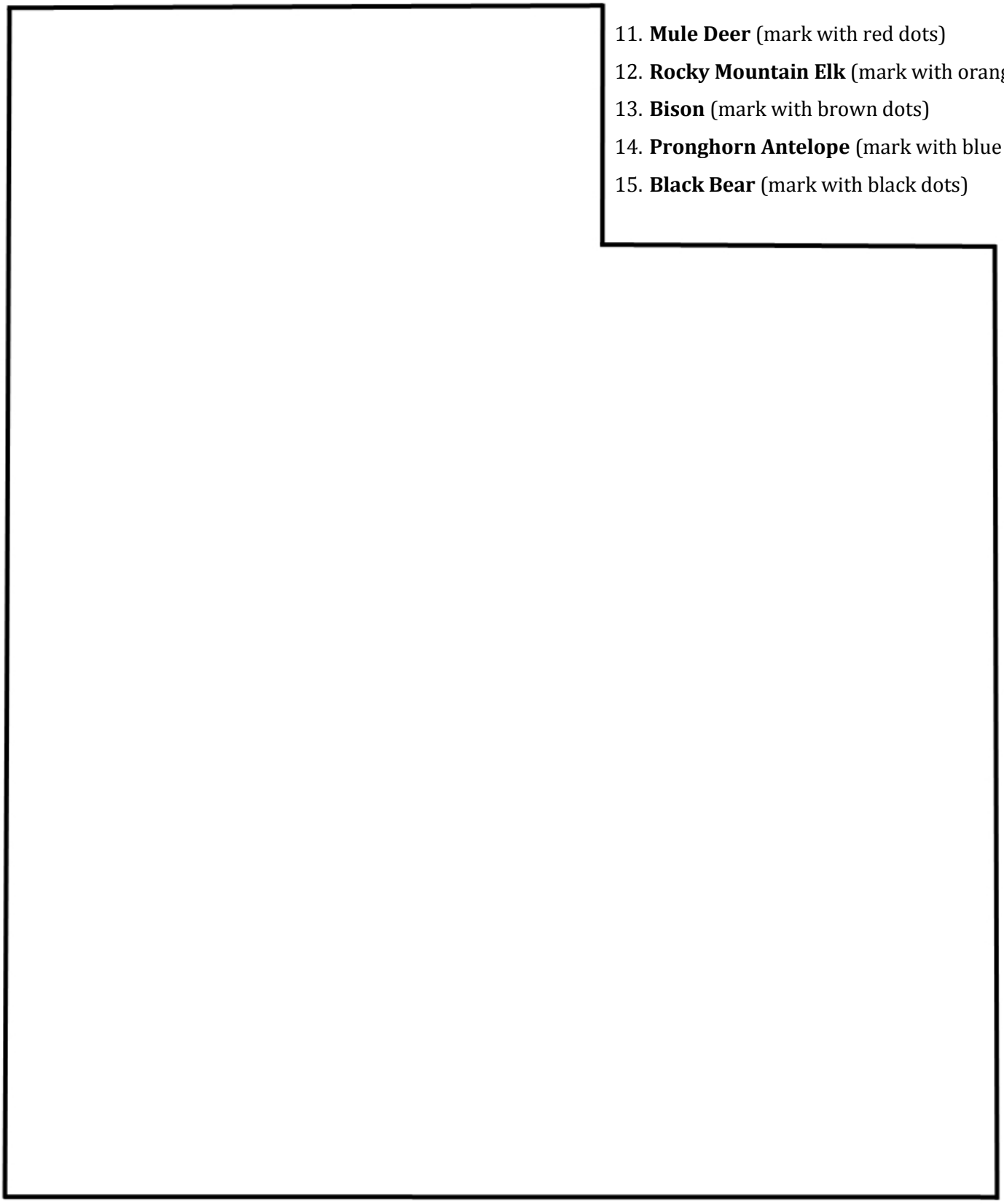

Directions: Use the "Utah's Wildlife" Map to mark the locations of the following animals:

11. **Mule Deer** (mark with red dots)
12. **Rocky Mountain Elk** (mark with orange dots)
13. **Bison** (mark with brown dots)
14. **Pronghorn Antelope** (mark with blue dots)
15. **Black Bear** (mark with black dots)

NATURAL RESOURCES MAP

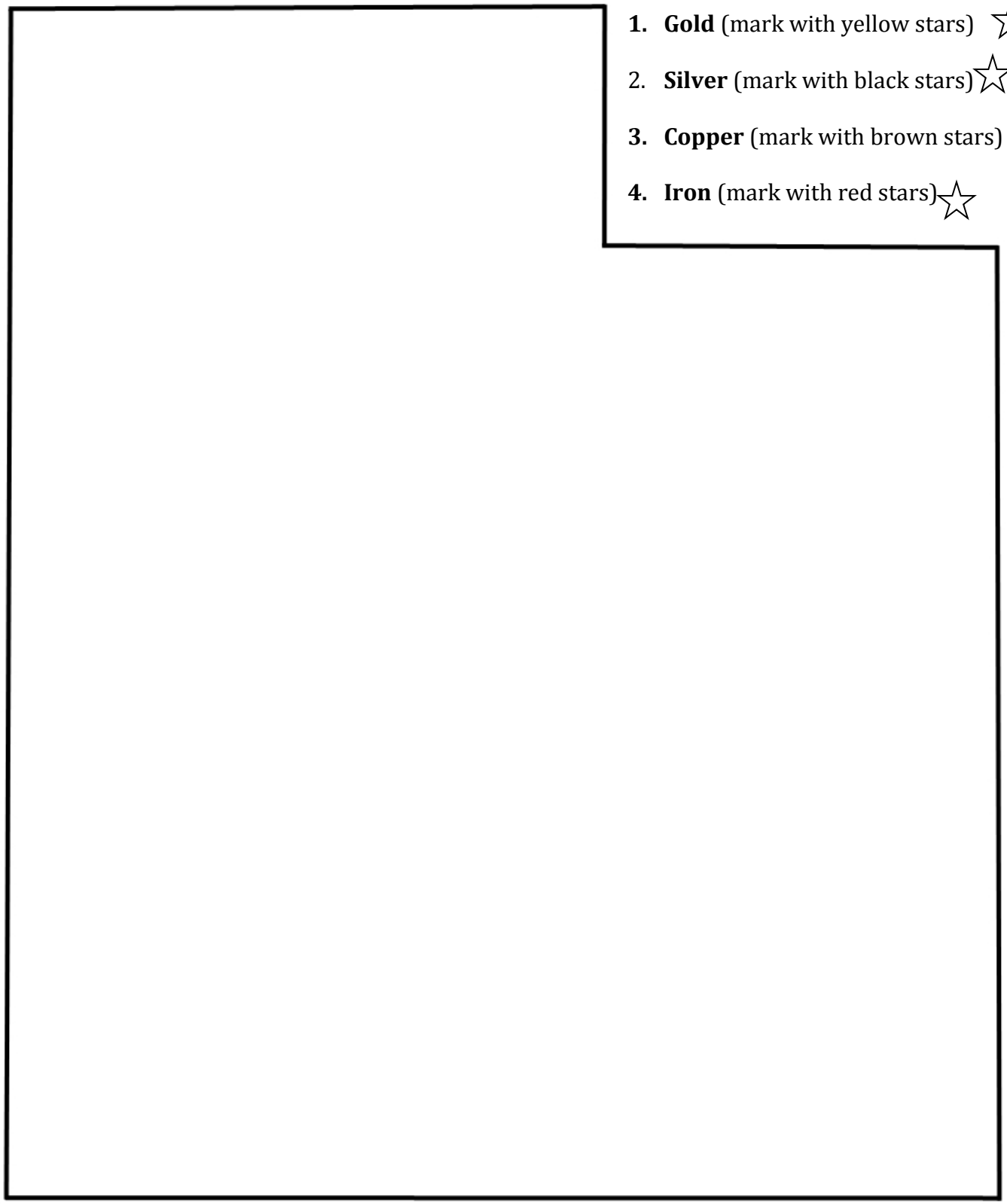

Directions: Using the "Mining in Utah" Map, locate the areas of the following precious resources in Utah:

1. **Gold** (mark with yellow stars) ☆
2. **Silver** (mark with black stars) ☆
3. **Copper** (mark with brown stars) ☆
4. **Iron** (mark with red stars) ☆

CLIMATE MAP

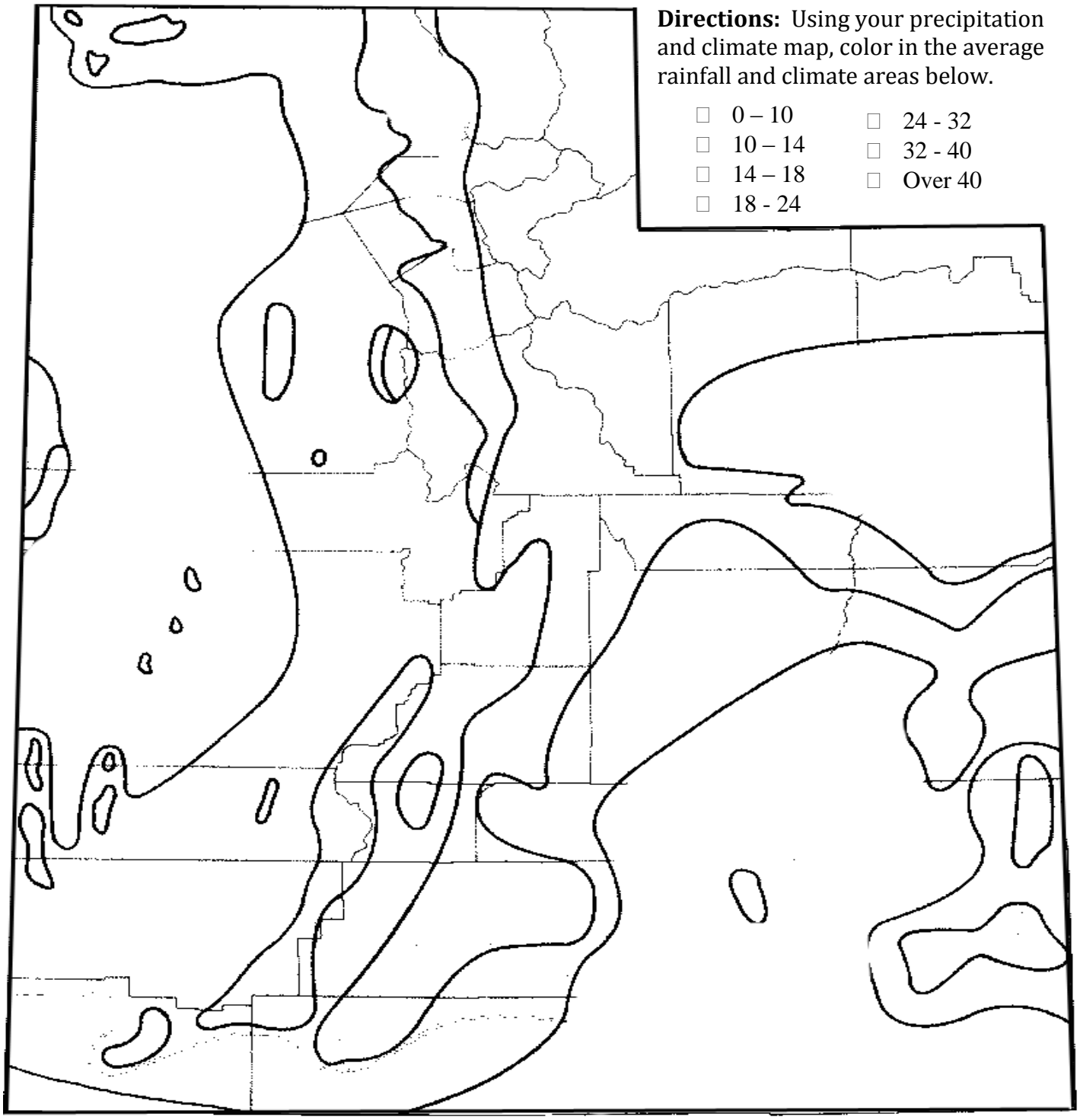

Climate measures the average temperature and rainfall in a location over a year.

Directions: Using your precipitation and climate map, color in the average rainfall and climate areas below.

- ☐ 0 – 10
- ☐ 10 – 14
- ☐ 14 – 18
- ☐ 18 - 24
- ☐ 24 - 32
- ☐ 32 - 40
- ☐ Over 40

LEGEND

- ☐ **Highland Climate:** Rainy and cold (depending on elevation)
- ☐ **Steppe:** Semi- desert climate with occasional rain.
- ☐ **Hot Summer/Humid Continental:** Hot wet summer, cold snowy winter.
- ☐ **Desert:** Very dry all year

CITIES MAP

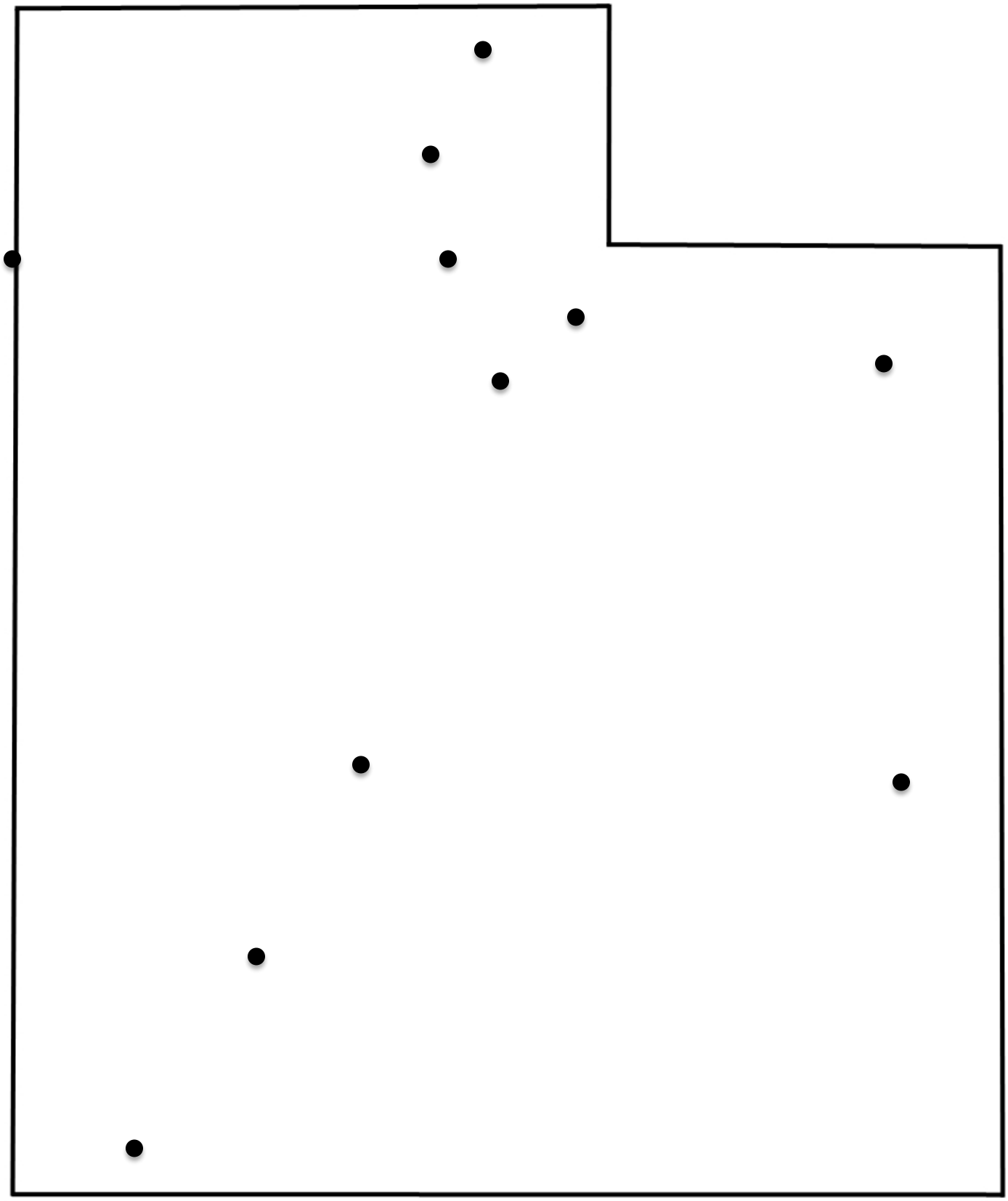

Directions: *Do NOT complete this page until directed by Mrs. Jones.*